Représentation des fractions décimales - Ecriture décimale d'une fraction.

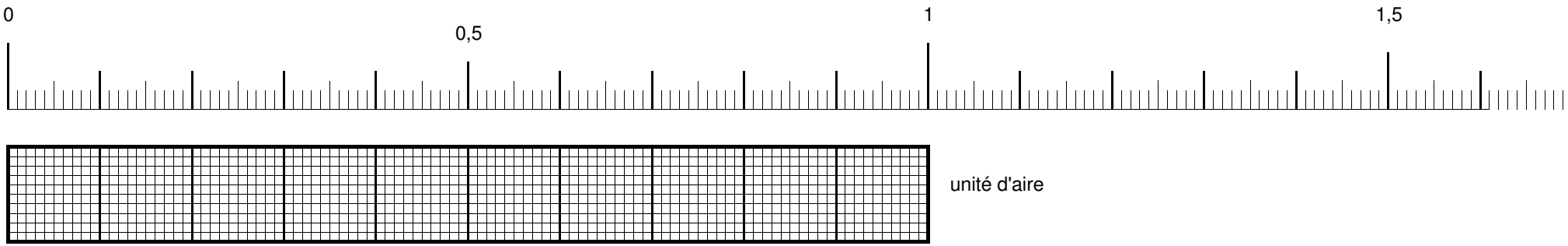

L'aire du rectangle ci-dessous, prise comme unité, a été divisée en 10, en 100 puis en 1000 parties égales:

unité d'aire

dixième de l'unité

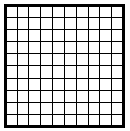

Indiquer l'aire des figures suivantes sous la forme d'une fraction puis d'un nombre décimal:

A 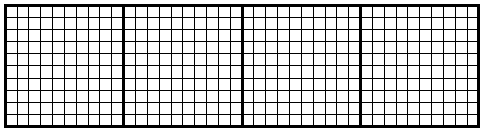 A =

B 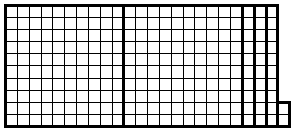 B =

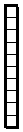

centième de l'unité

millième de l'unité

C 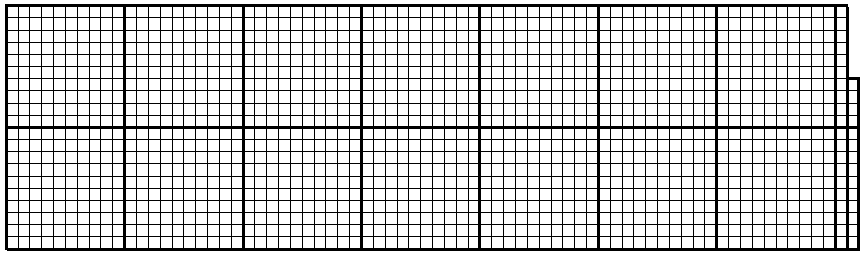 C =

D 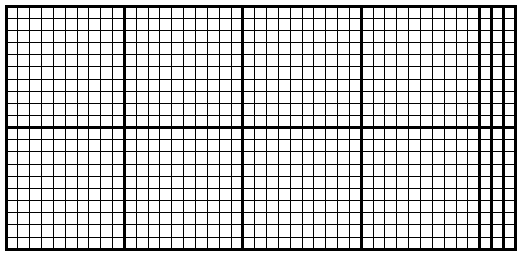 D =

E 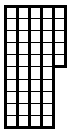

E =

F 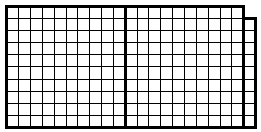

F =

L'aire du rectangle ci-dessous est prise comme unité : 1

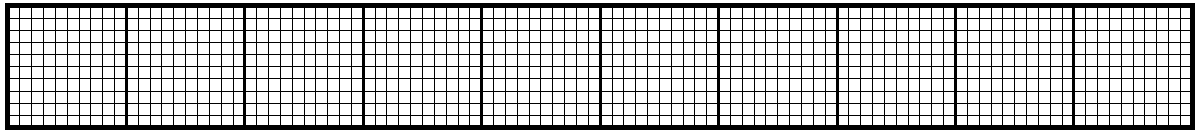

$\frac{1}{10}$

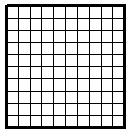

$\frac{1}{100}$

$\frac{1}{1000}$

Indiquer l'aire des figures suivantes à l'aide d'une fraction puis d'un nombre décimal :

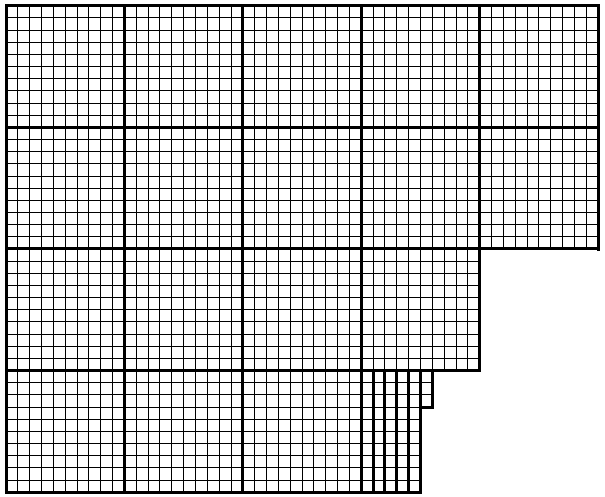

A =

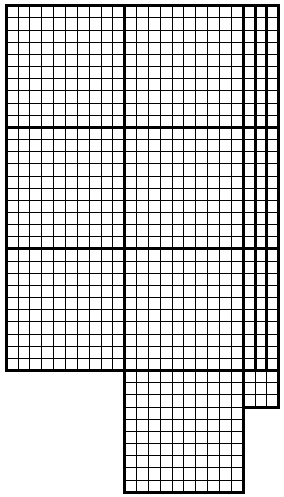

B =

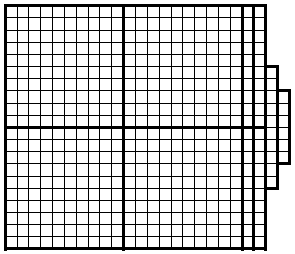

C =

D =

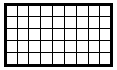

E =

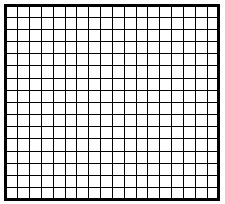

K =

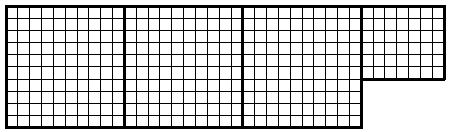

F =

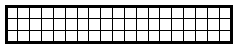

G =

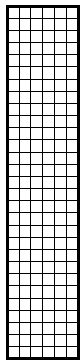

H =

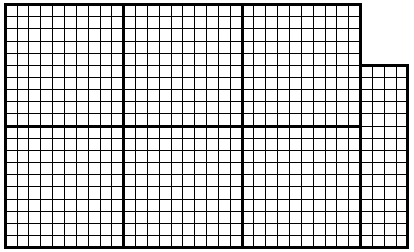

I =

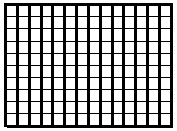

J =

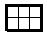

L =

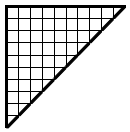

M =